8 WORKSHEET A

1. Which is the taller building?
Tick (✓) the correct box.

a.

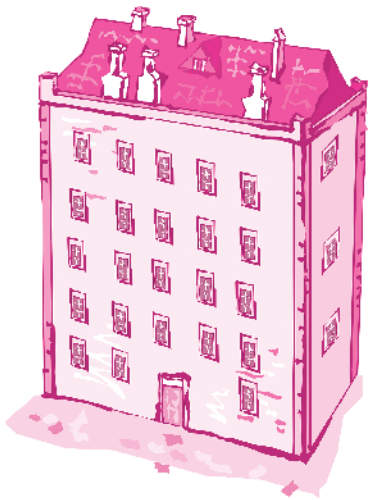

b.

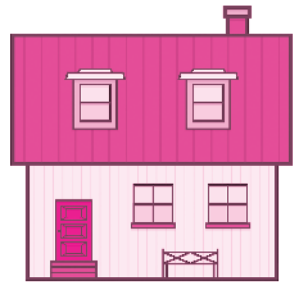

2. Who is shorter? Tick (✓) the correct box.

a.

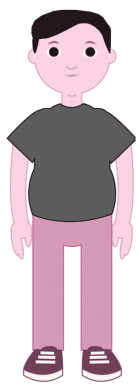

b.

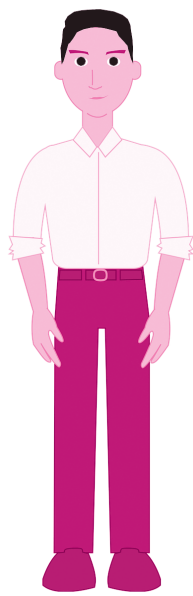

3. Which skirt is longer? Tick (✓) the correct box.

a.

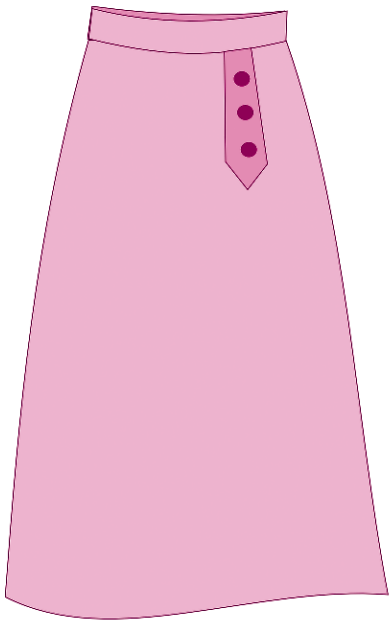

b.

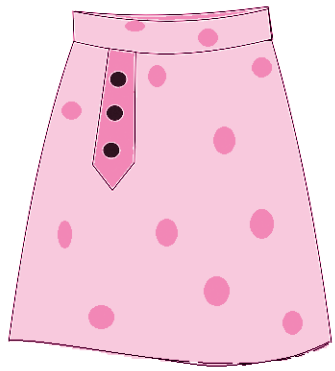

4. Which tree is the shortest? Tick (✓) the correct box.

a.

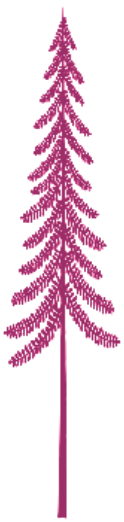

b.

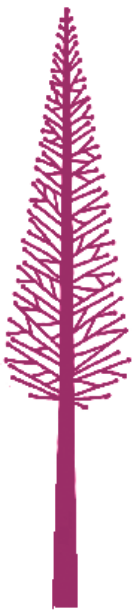

c.

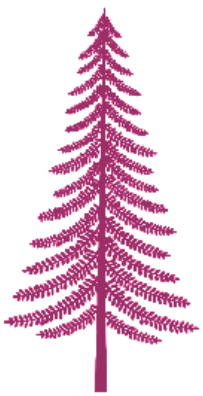

8 WORKSHEET B

1. Whose bag is lighter?
Tick (✓) the correct answer.

a.

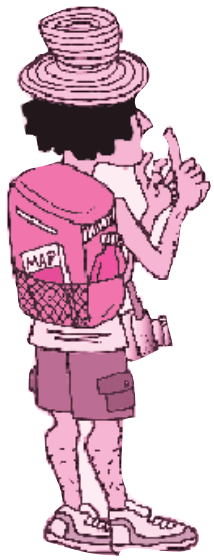

b.

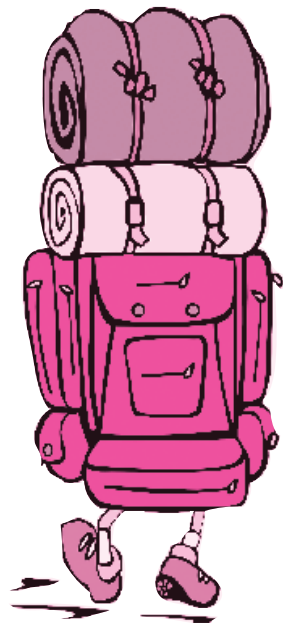

2. Tick (✓) the heaviest and cross (×) the lightest.

a. b. c.

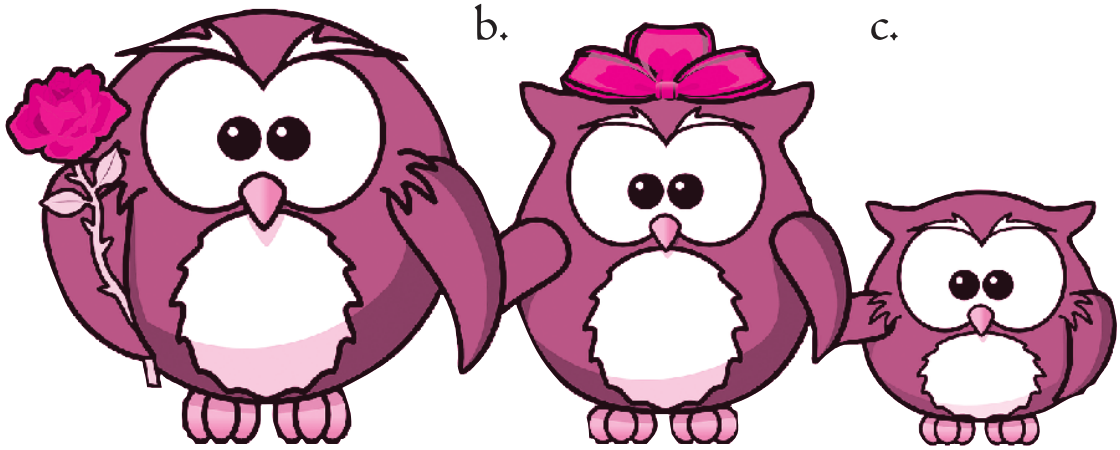

3. Look at the pictures and fill in the blanks.

a.

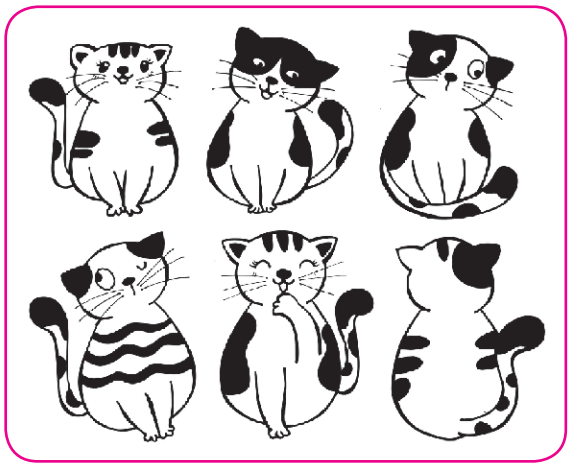

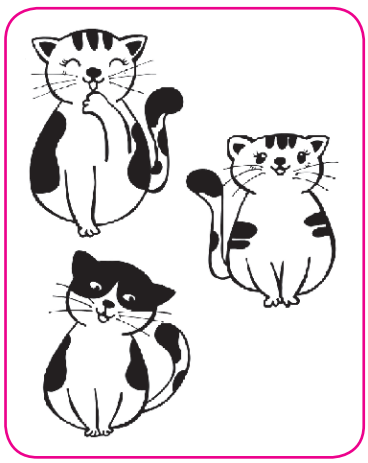

..... cats are heavier than ..... cats.

b.

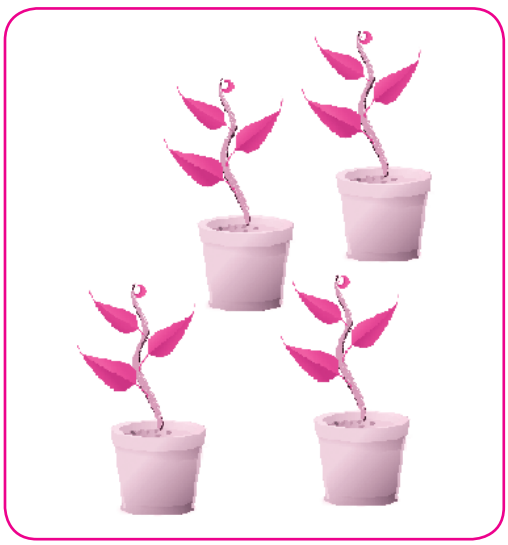

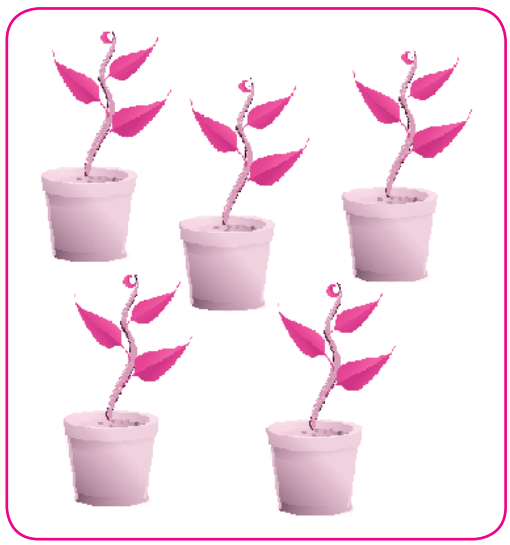

..... plants are lighter than ..... plants.